Can I write times to the quarter hour? (Blue)

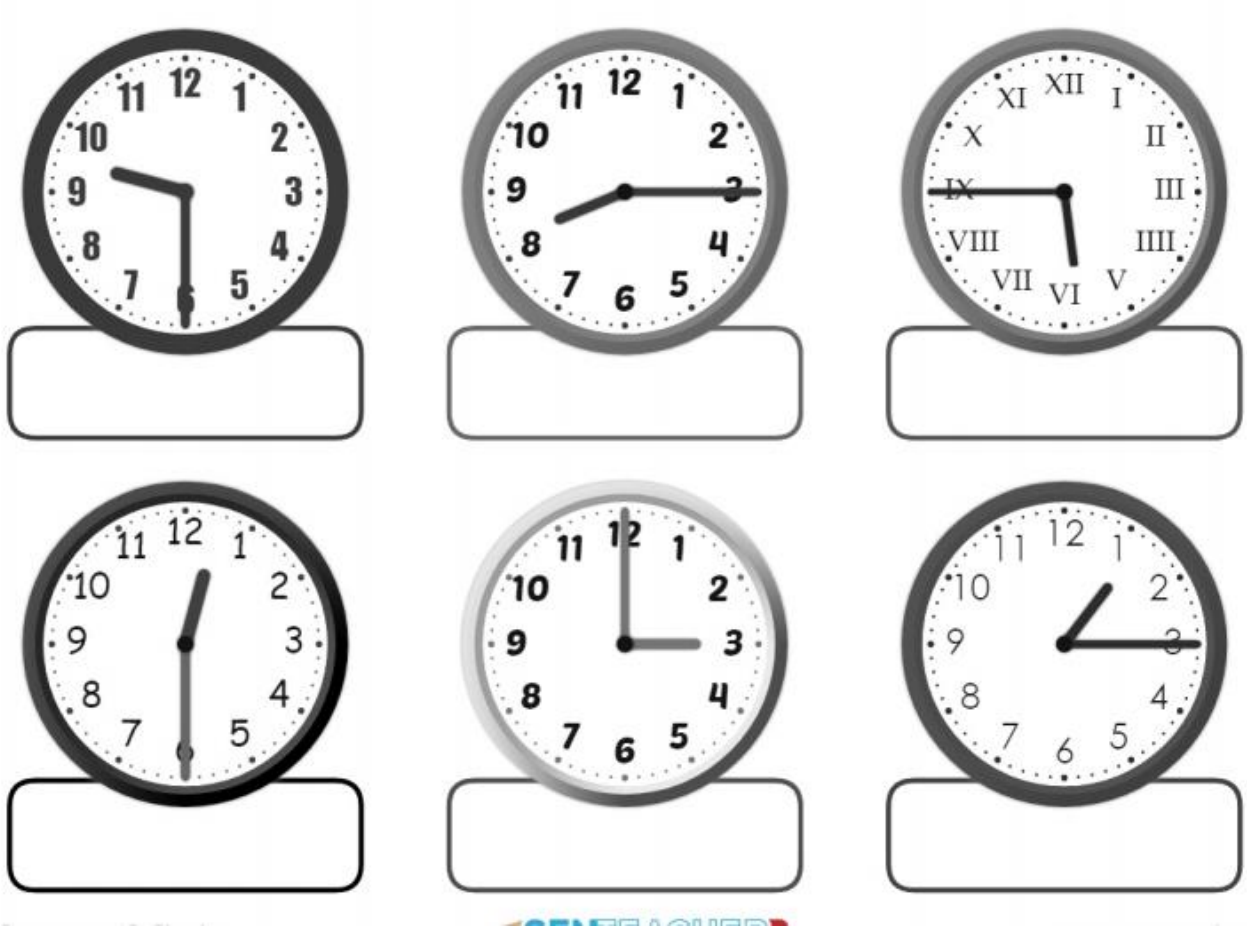

Can I draw times to the quarter hour? (Blue)

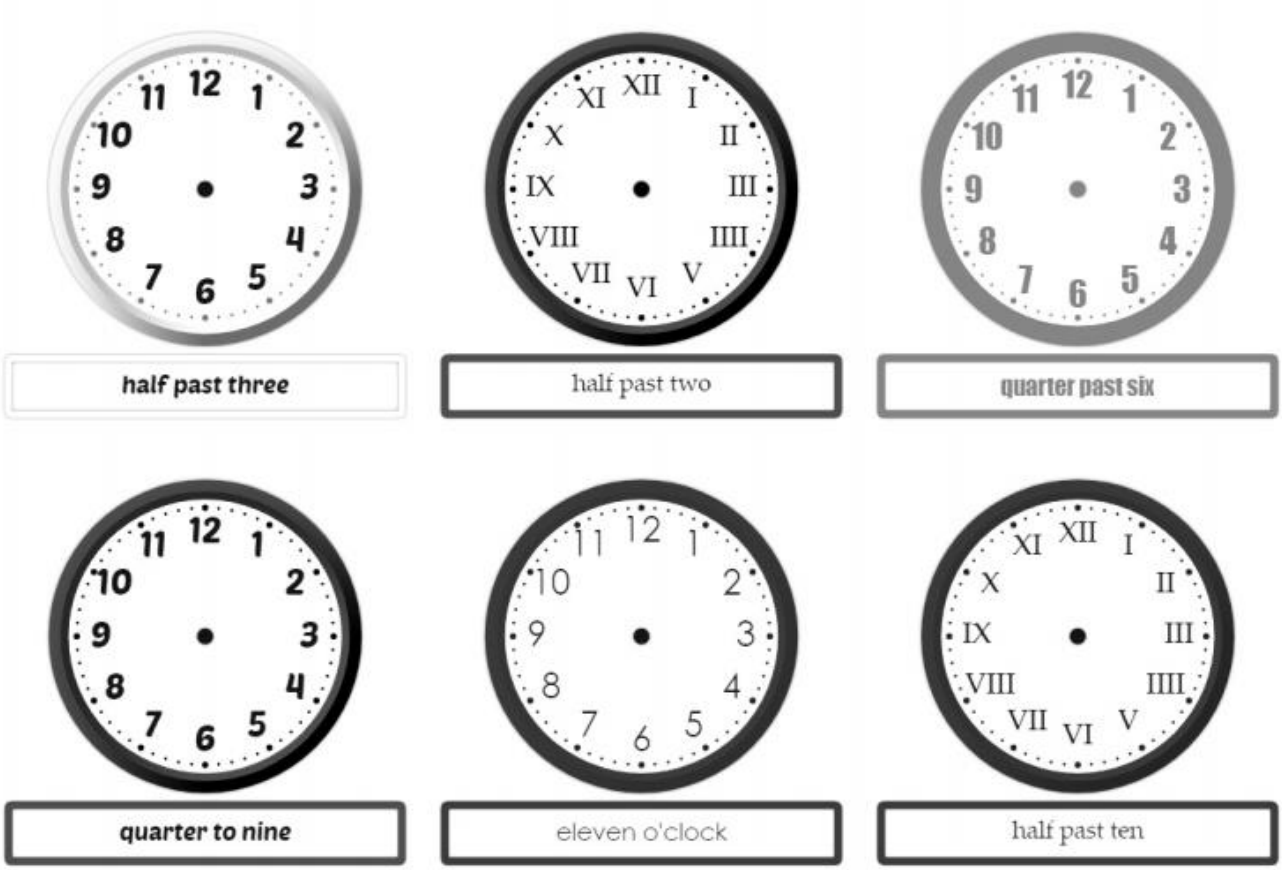

Can I write times to the nearest five minutes? (Purple/Green)

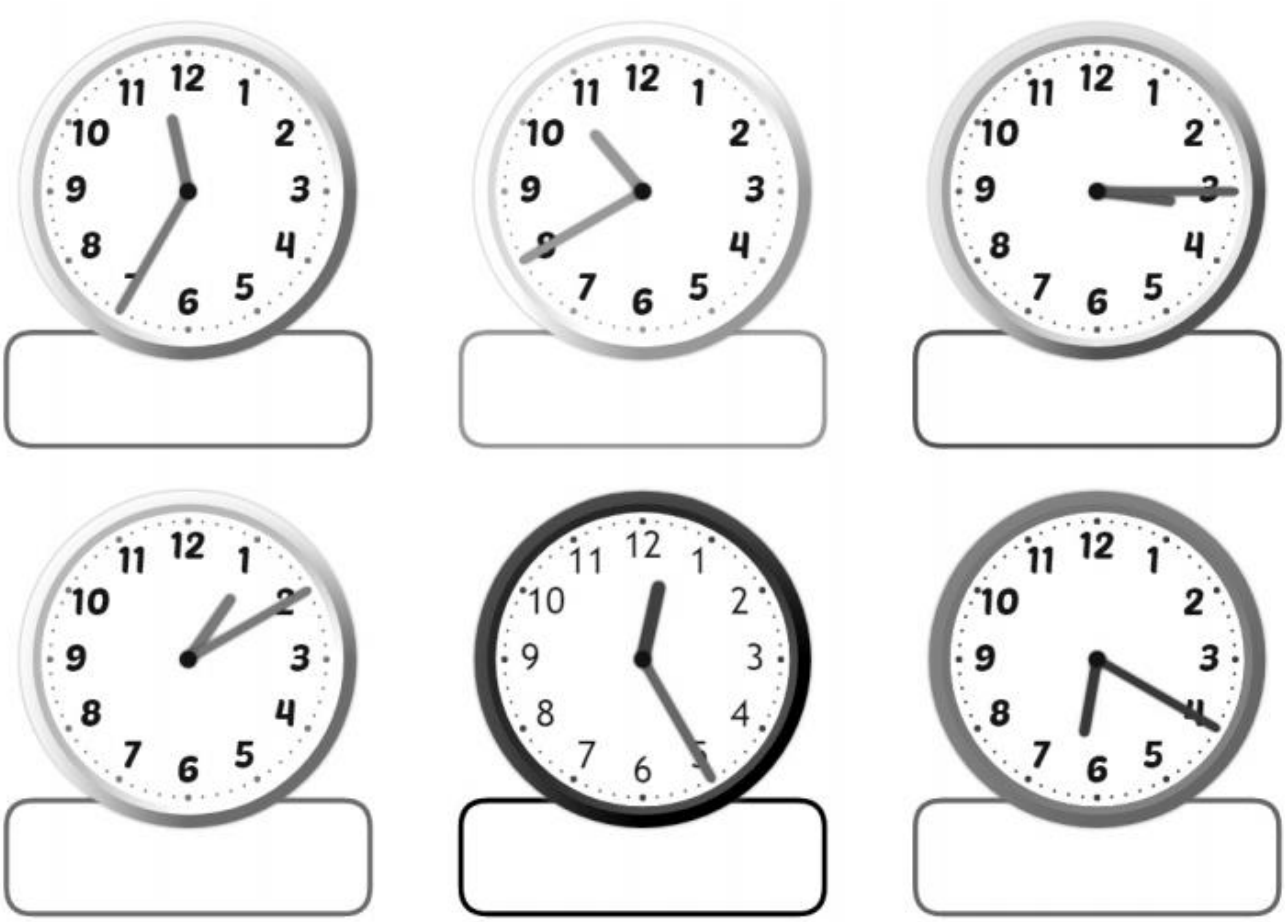

Can I draw times to the nearest five minutes? (Purple/Green)

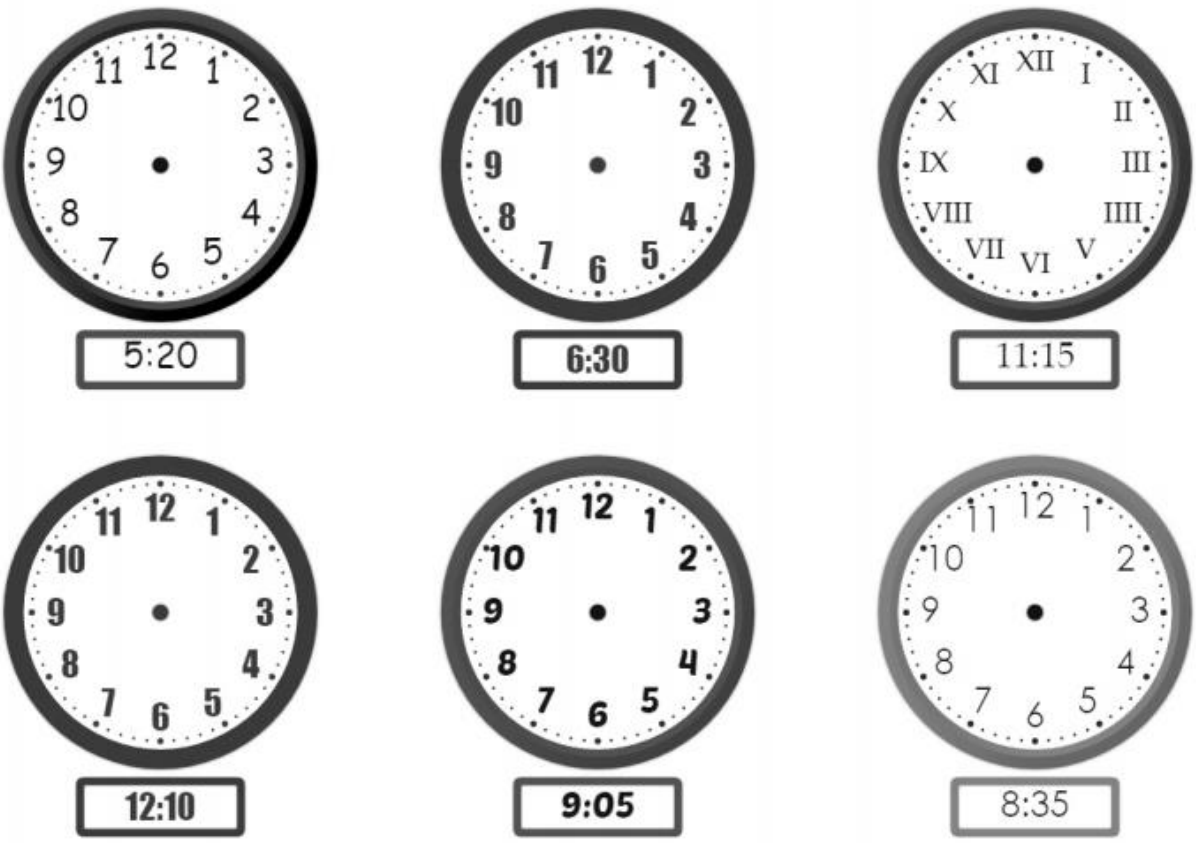

Can I write times to the nearest minute? (Yellow)

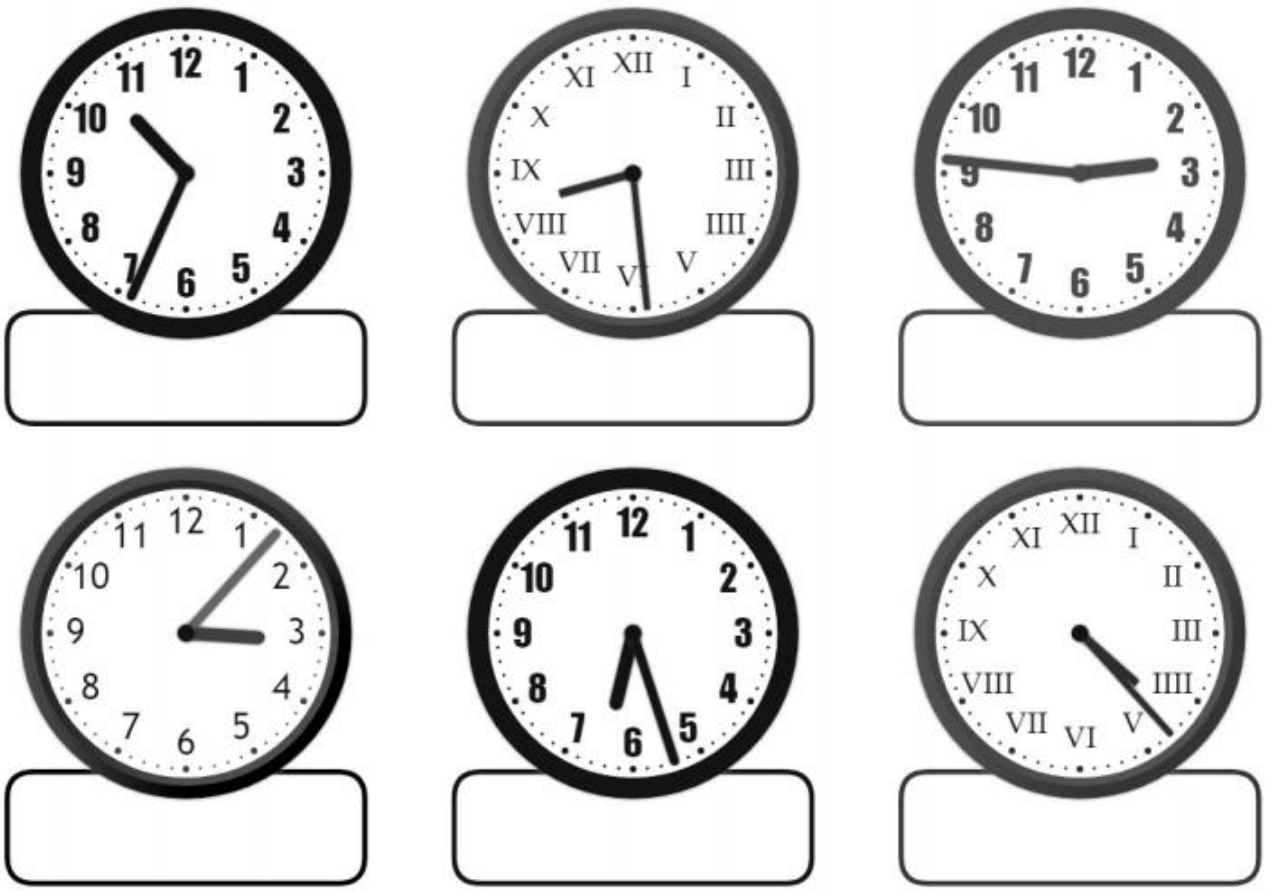

Can I draw times to the nearest minute? (Yellow)

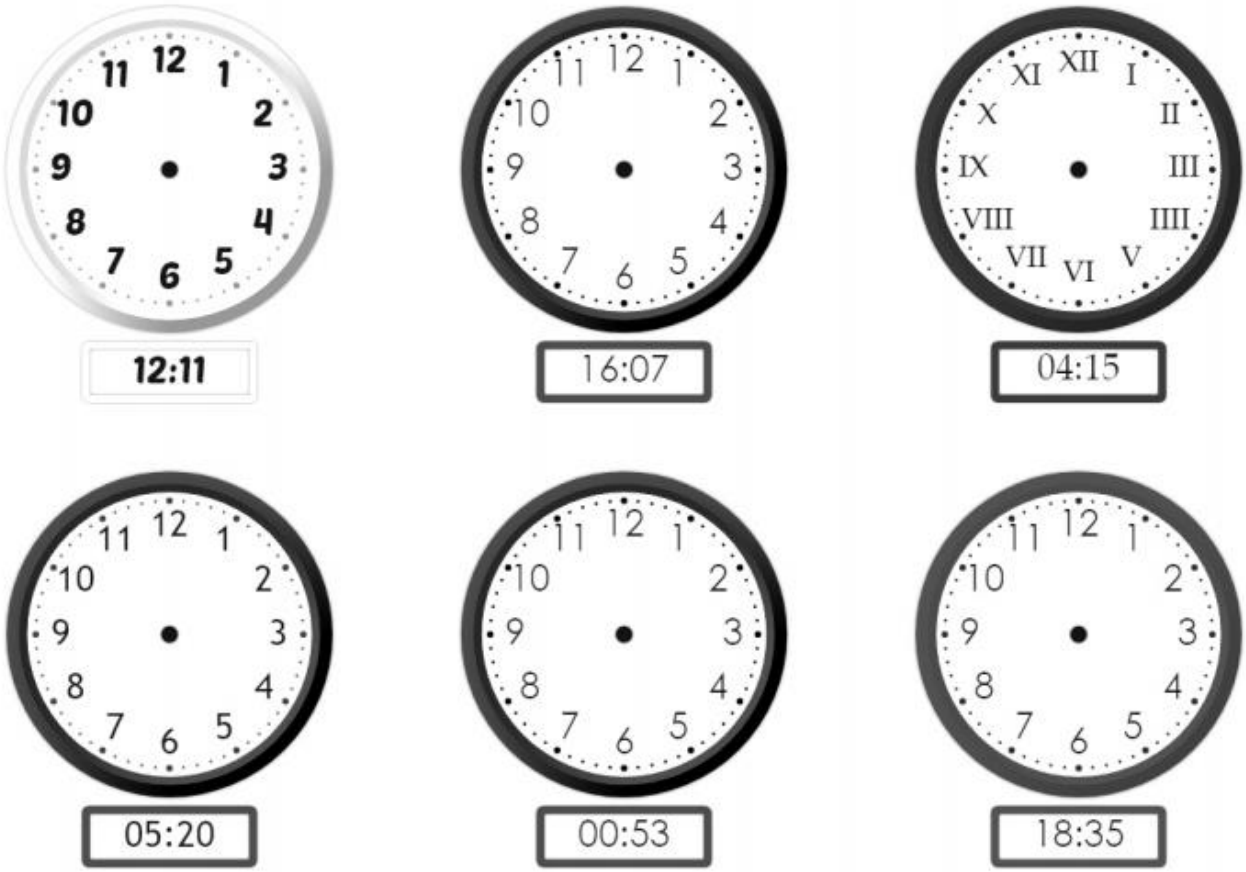